Complementary and Supplementary Angle Worksheet

Name _____ Date _____

1. If two angles add up to 180° they are _____ angles.

2. If two angles add up to 90°, they are _____ angles.

One angle of a pair of complementary angles is given. What is the measurement of the other angle?

3. 45° _____ 4. 82° _____ 5. 23° _____

One angle of a pair of supplementary angles is given. What is the measurement of the other angle?

6. 173° _____ 7. 75° _____ 8. 92° _____

9.

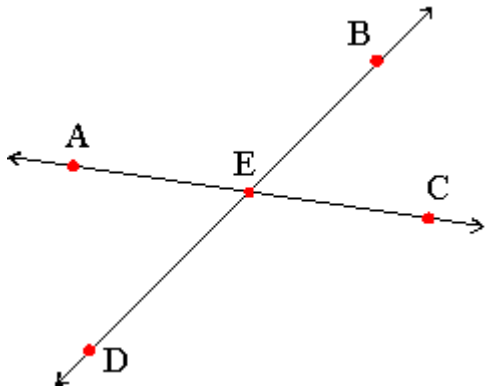

Name two pairs of supplementary angles in the figure below.

_____, _____

10.

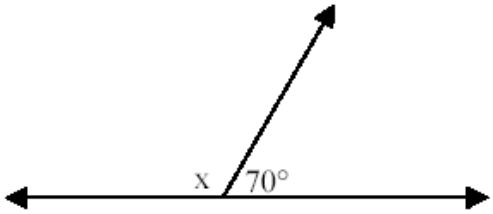

These two angles are:

Supplementary _____
Complementary _____
Angle x = _____

11.

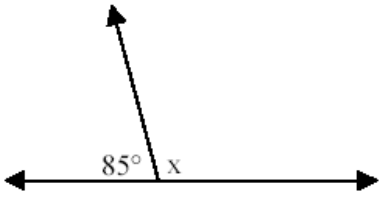

These two angles are:

Supplementary _____
Complementary _____
Angle x = _____

12.

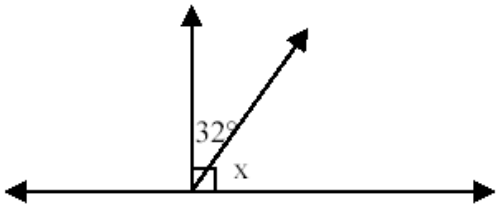

These two angles are:

Supplementary _____
Complementary _____
Angle x = _____

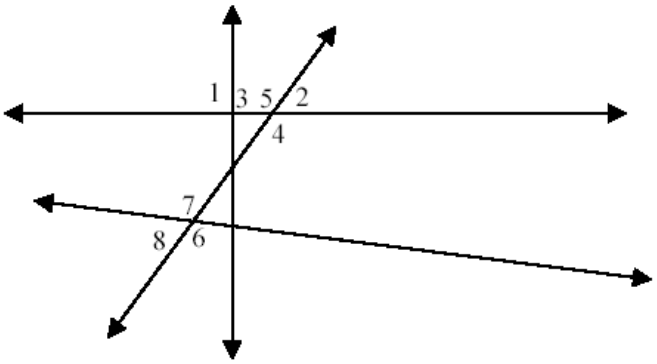

Given: $\angle 1 = 90°$
$\angle 2 = 34°$
$\angle 6 = 137°$

13. < 3 = _____°

14. < 8 = _____°

15. < 4 = _____°